SAAT KAÇ?

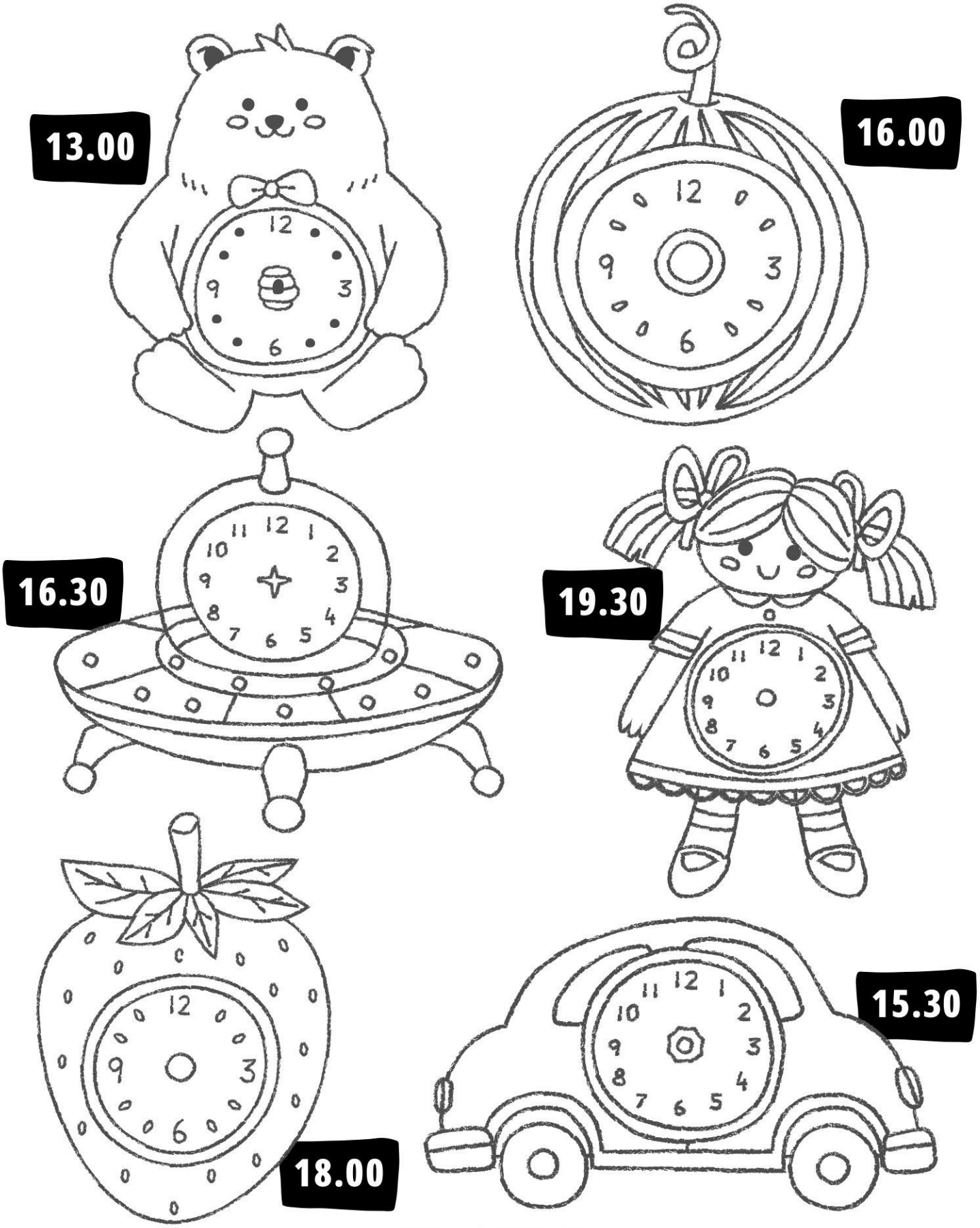

Öğleden sonra şeklinde verilen saatleri analog saat üzerine akrep ve yelkovan çizerek gösterelim, resmi boyayalım.

SAAT KAÇ?

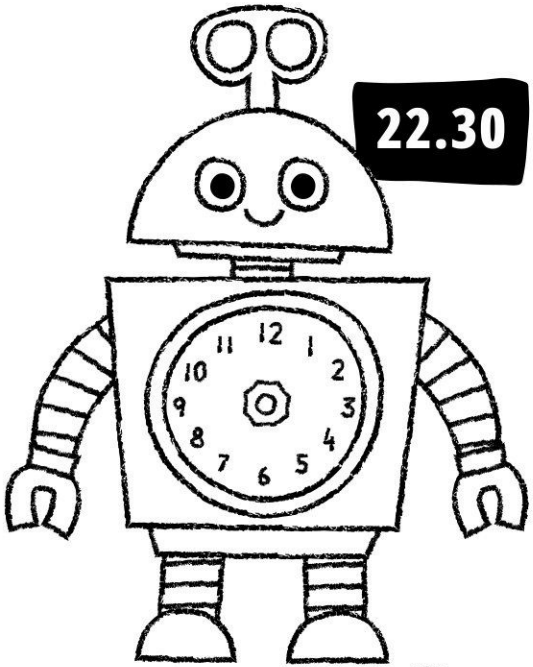

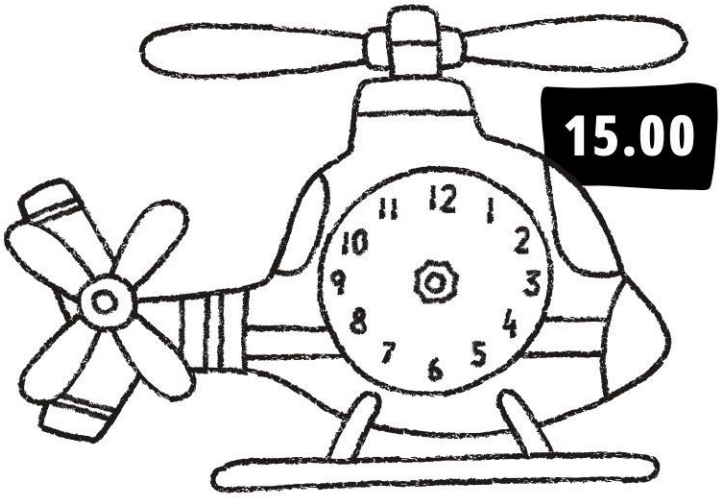

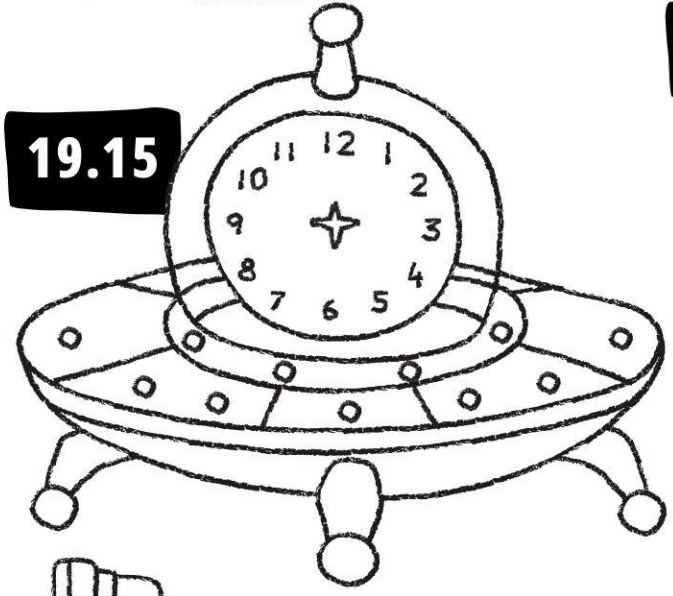

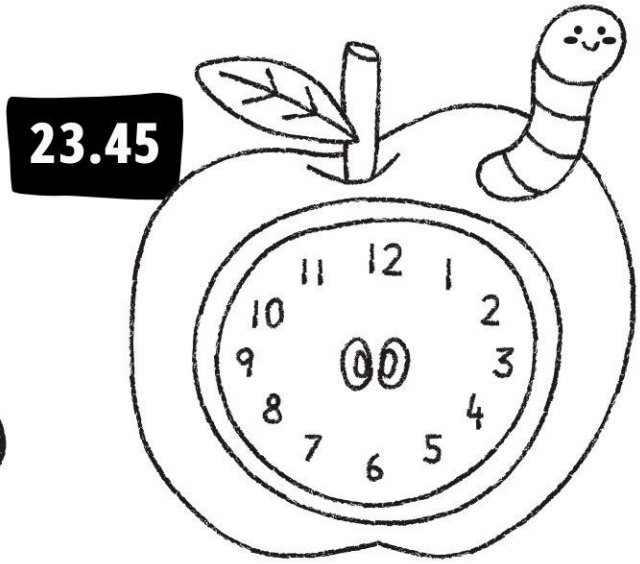

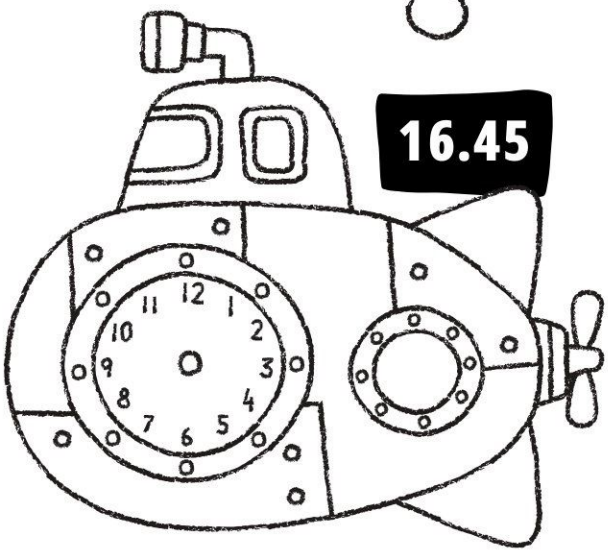

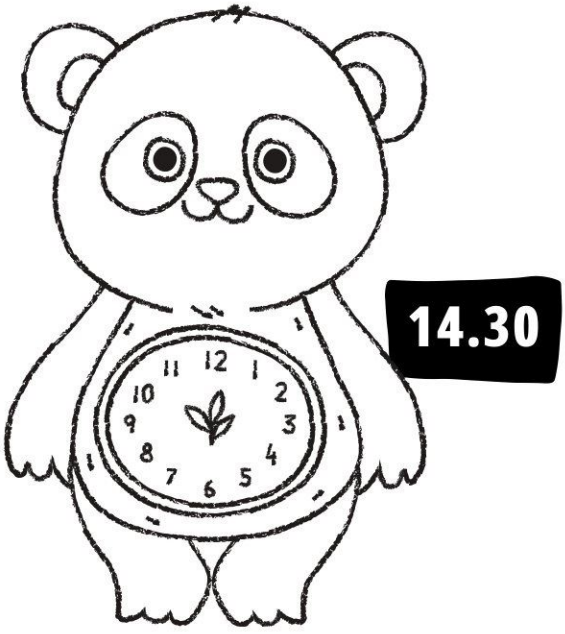

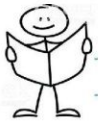

Öğleden sonra şeklinde verilen saatleri analog saat üzerine akrep ve yelkovan çizerek gösterelim, resmi boyayalım.

TAM, YARIM, ÇEYREK SAATLER

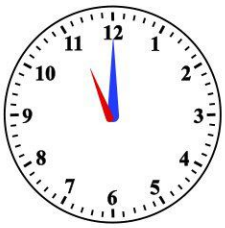

11:00

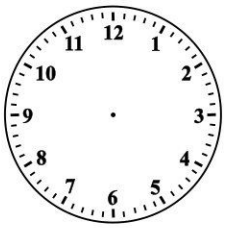

07:00

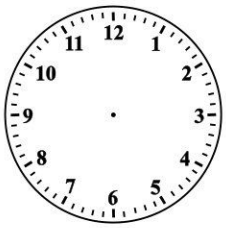

09:30

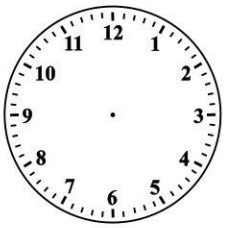

08:30

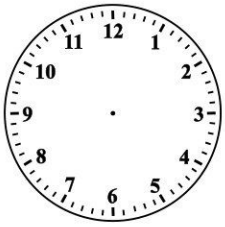

11:15

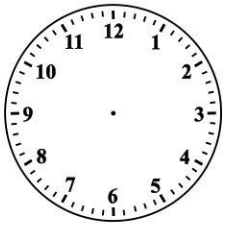

12:15

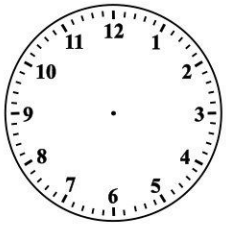

15:00

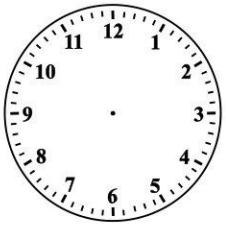

19:00

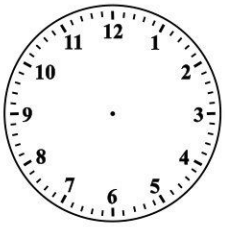

16:00

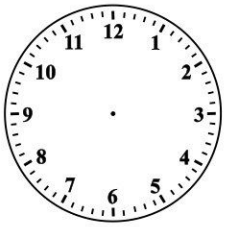

17:30

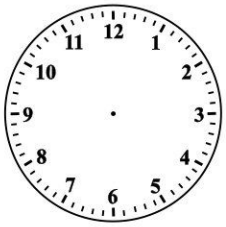

20:15

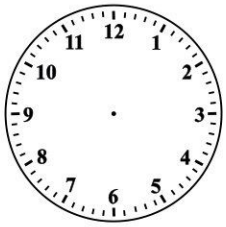

21:15

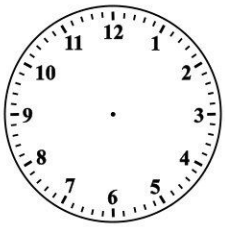

23:45

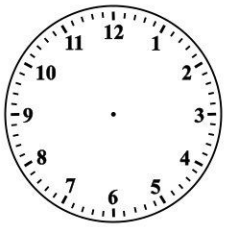

22:15

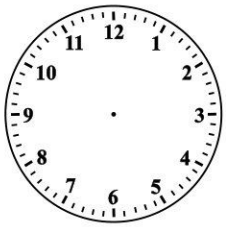

22:00

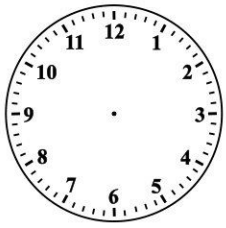

13:30

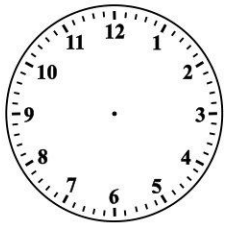

06:45

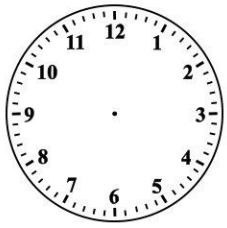

02:30

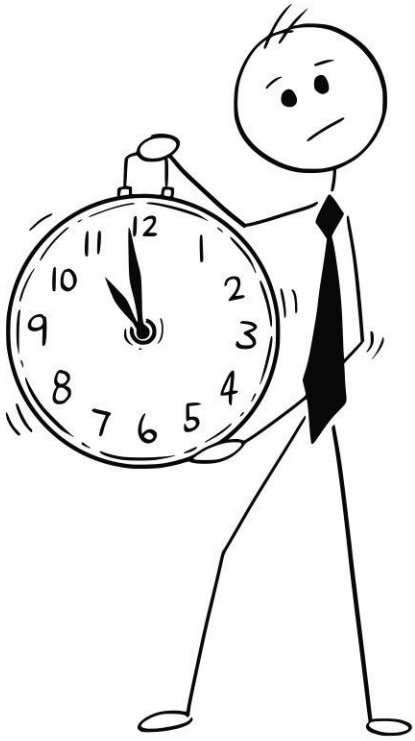

SAATLERİ AYARLAYALIM

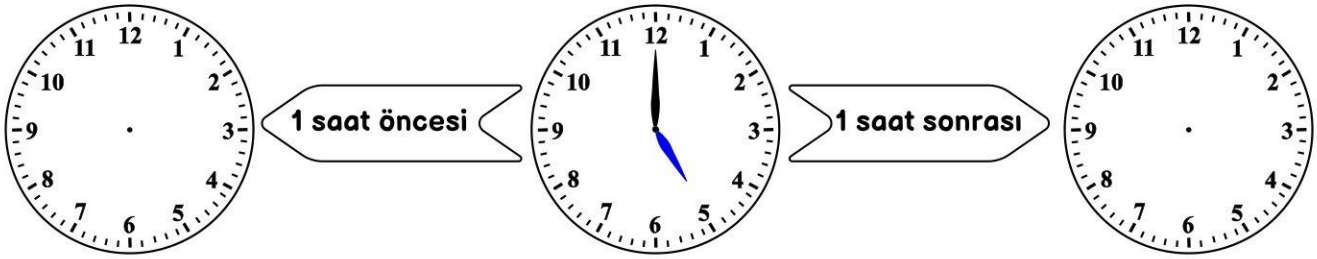

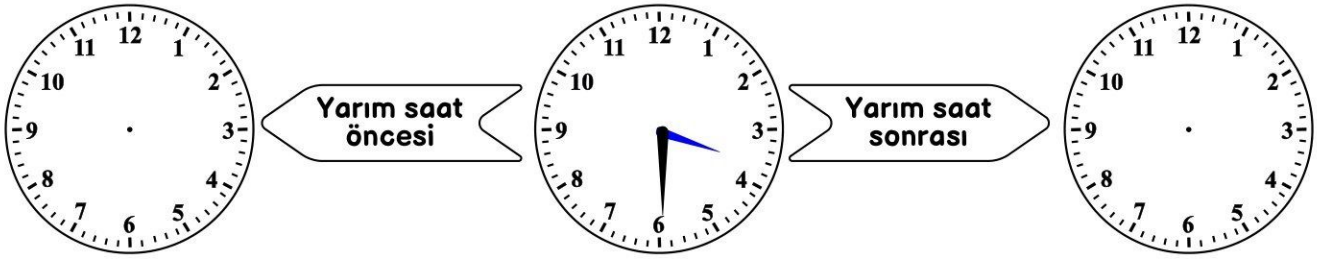

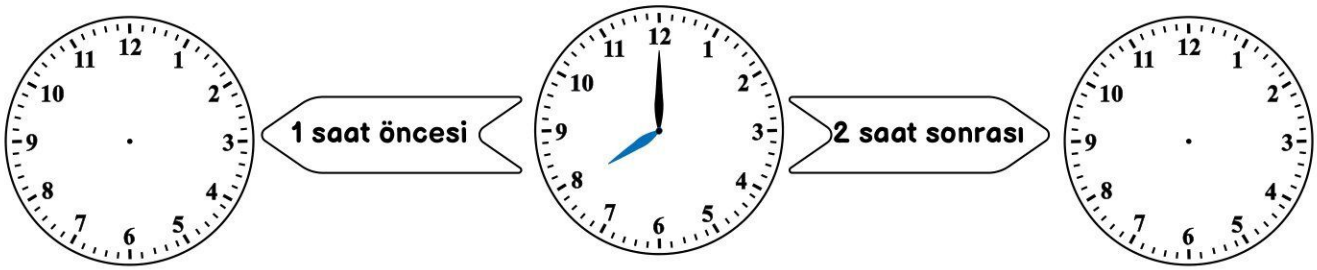

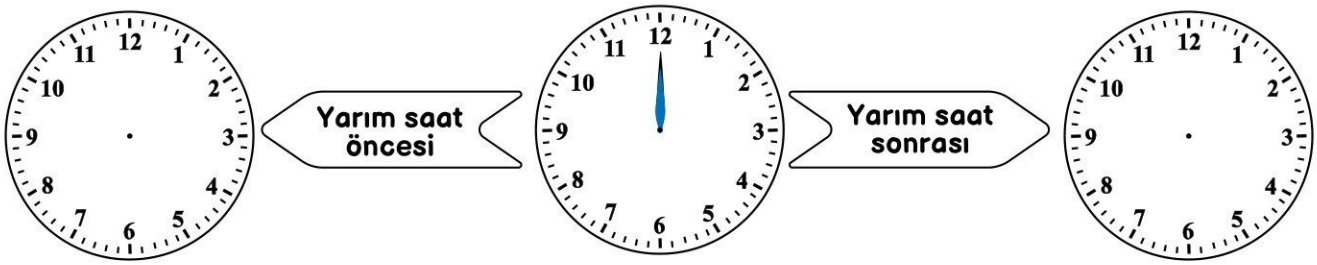

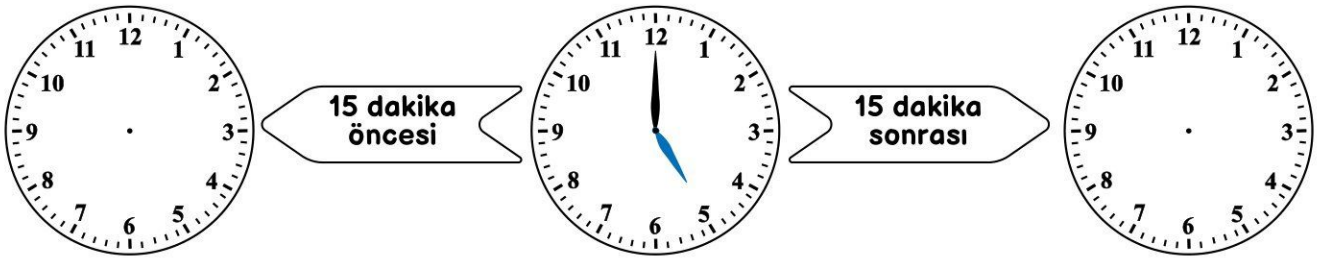

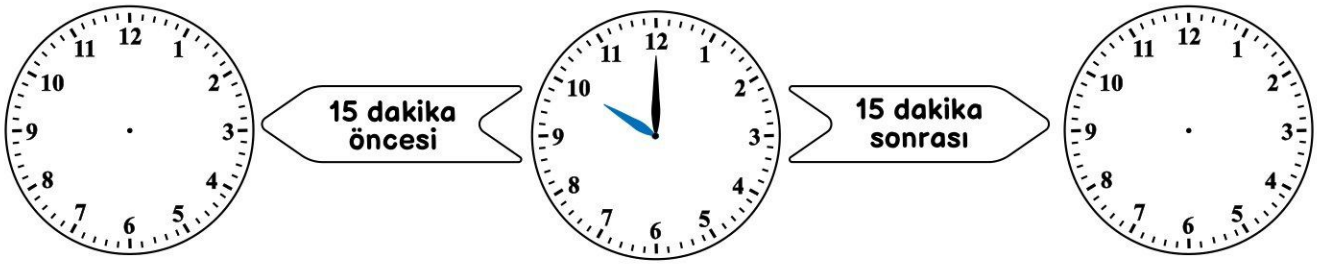